METRIC MANIA!

SKILLS PRACTICE WORKSHEETS

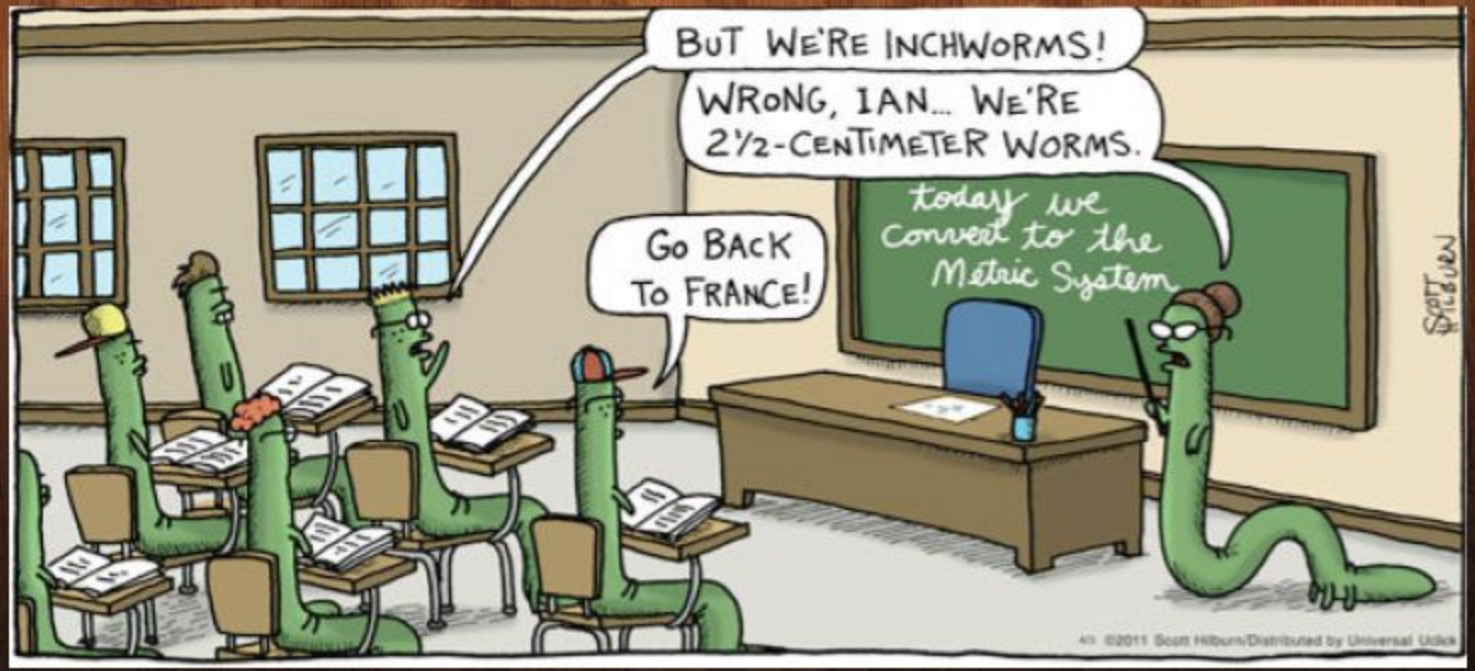

LESSON 1: LENGTH

Directions - Answer each of the following in the space provided.

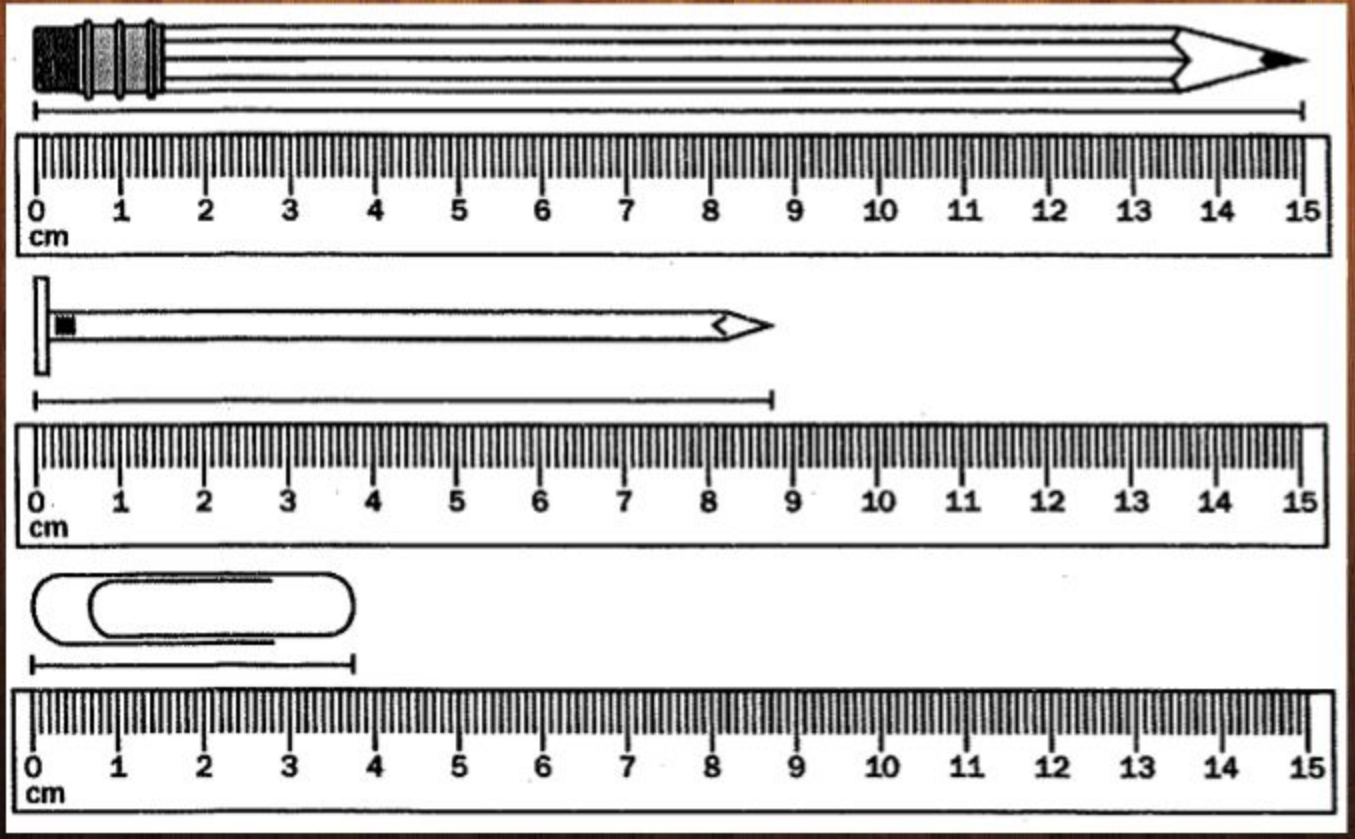

15 cm

8.8 cm

3.8 cm

LESSON 1: LENGTH

Directions - Answer each of the following in the space provided.

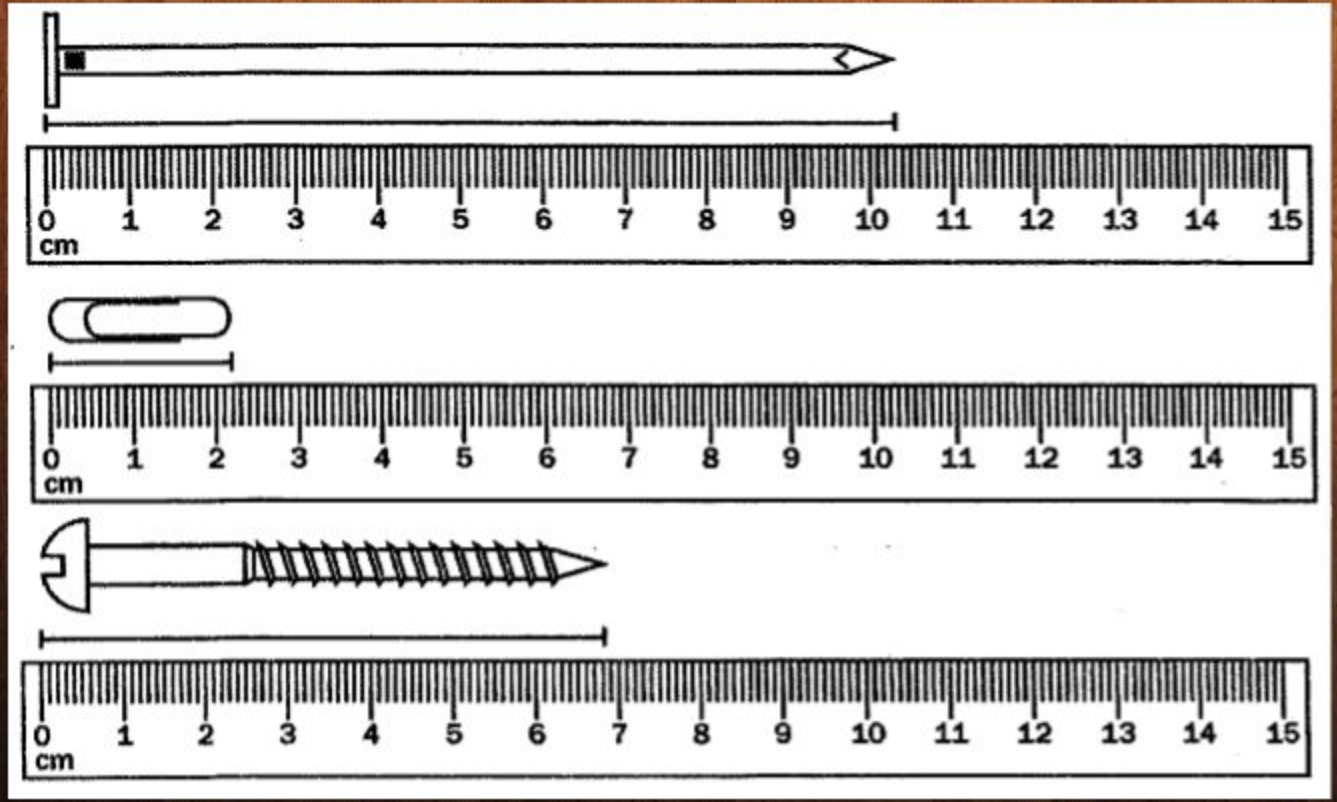

103 mm

22 mm

68 mm

LESSON 2: MASS

Directions - Answer each of the following in the space provided.

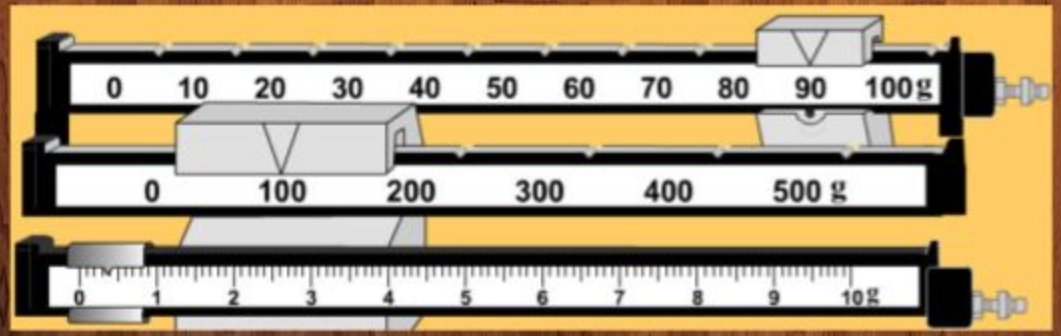

190.4 g

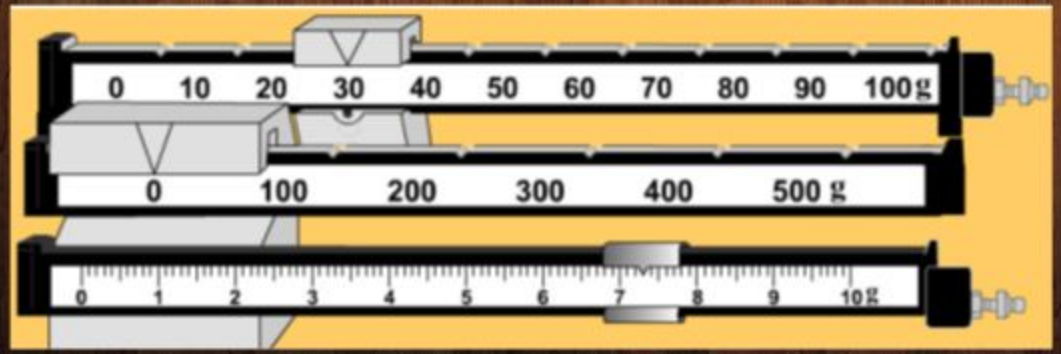

37.3 g

LESSON 3: VOLUME

Directions - Answer each of the following in the space provided.

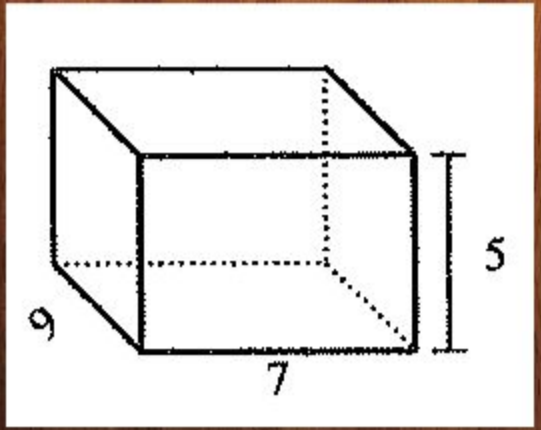

315 cm^3

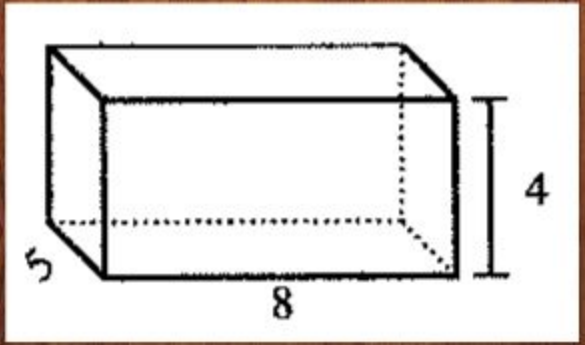

160 cm^3

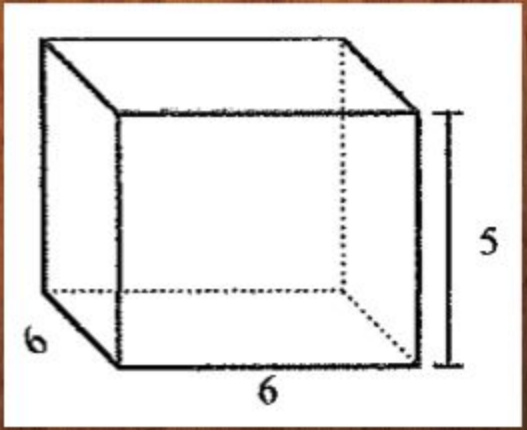

180 cm^3

LESSON 3: VOLUME

Directions - Answer each of the following in the space provided.

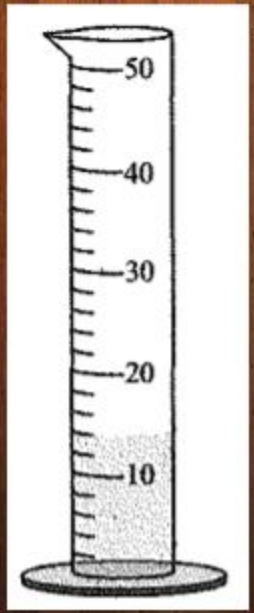

14 mL

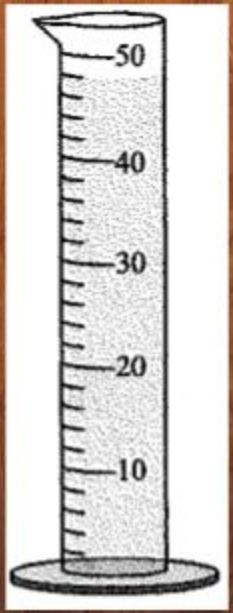

48 mL

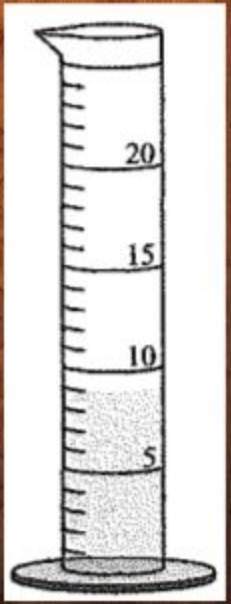

9 mL

LESSON 3: VOLUME

Directions - Answer each of the following in the space provided.

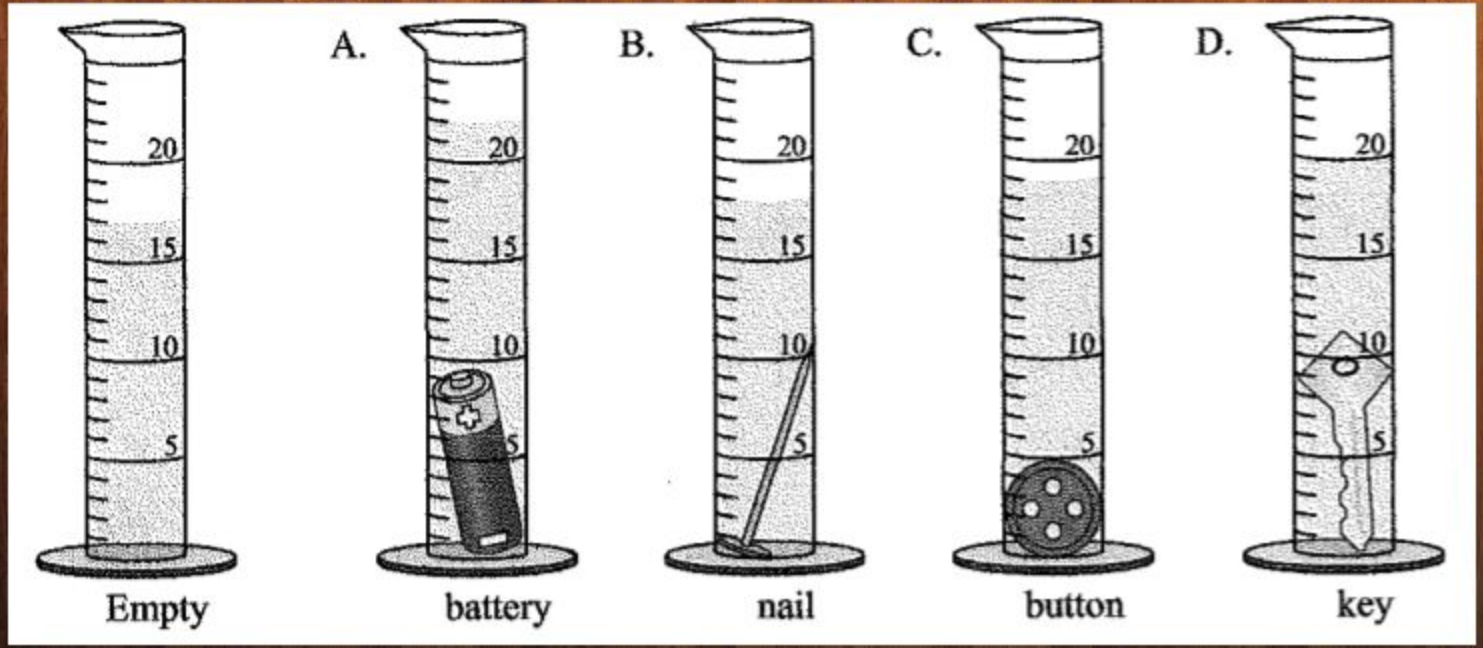

Which object has the GREATEST volume?

battery

Which object has the LEAST volume?

nail

17 mL

5 mL

1 mL

2 mL

3 mL

Review your work and submit to turn it in!

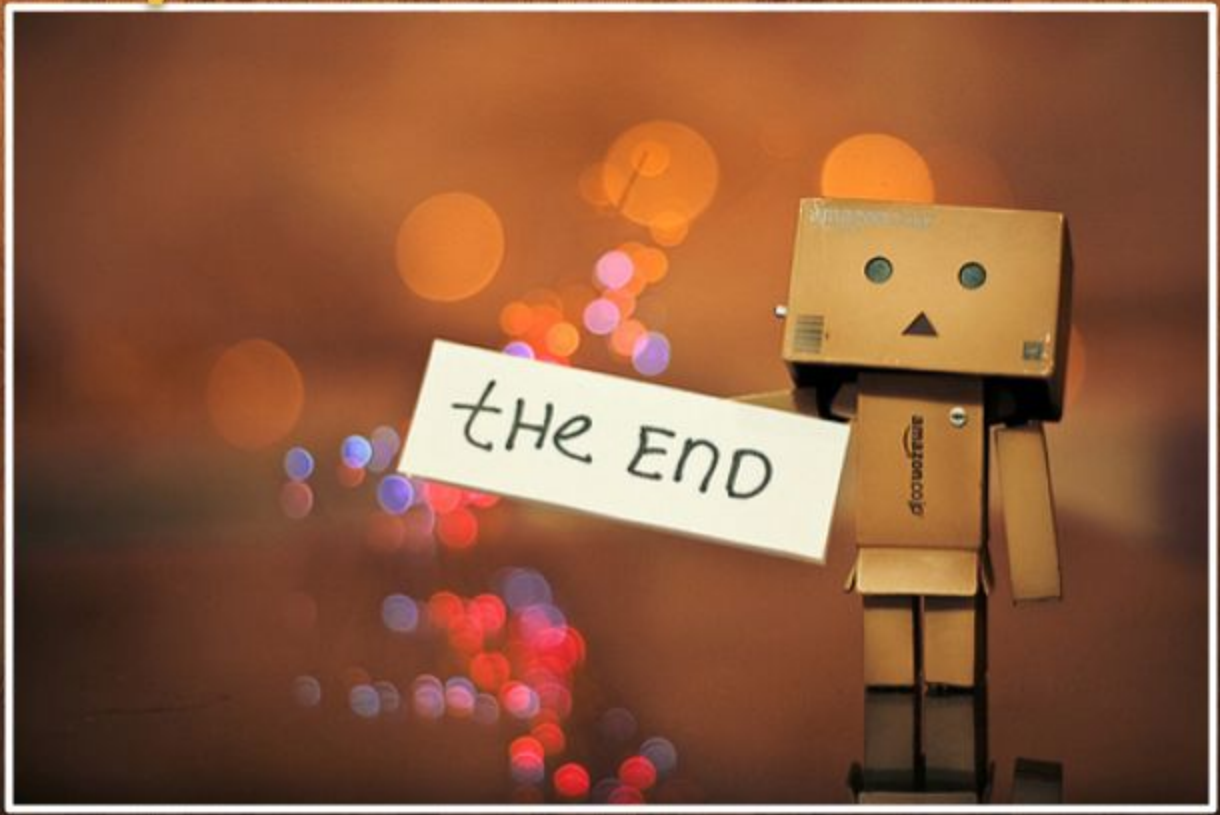